Fractions

Name_____

Write a fraction for each shape that matches the amount that is shaded.

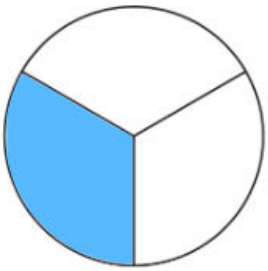

Fraction_____

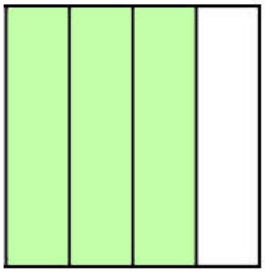

Fraction_____

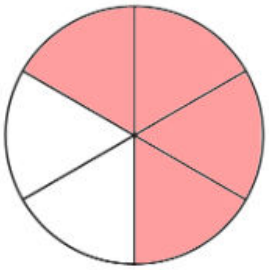

Fraction_____

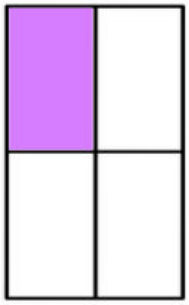

Fraction_____

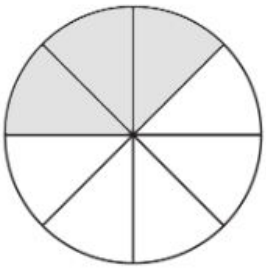

Fraction_____

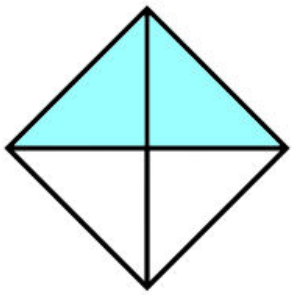

Fraction_____

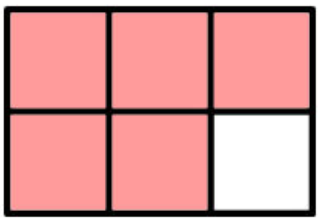

Fraction_____

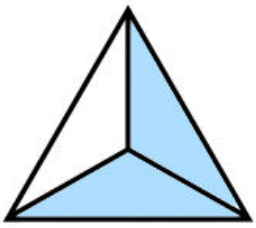

Fraction_____

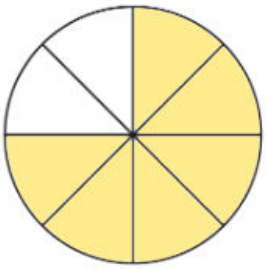

Fraction_____

RoomRecess.com