Counting Coins

Name_____ Date_____

Find the value of each set of coins.

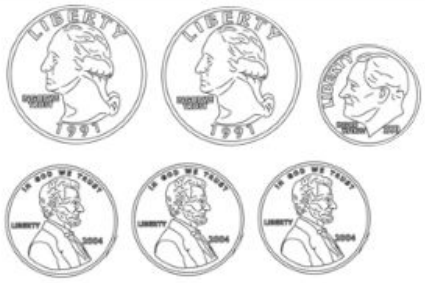

Value_____

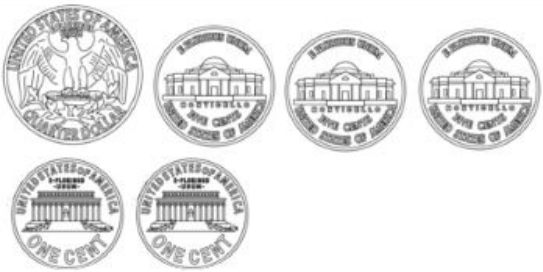

Value_____

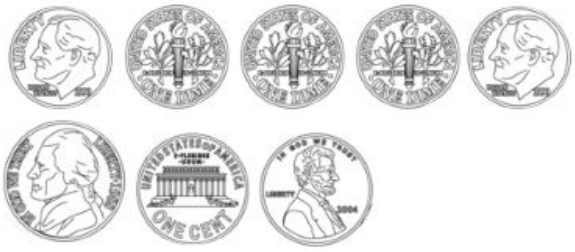

Value_____

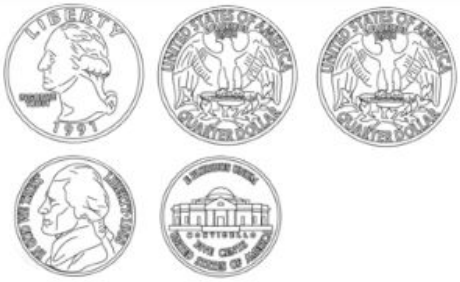

Value_____

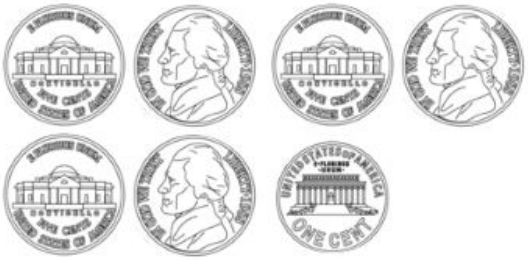

Value_____

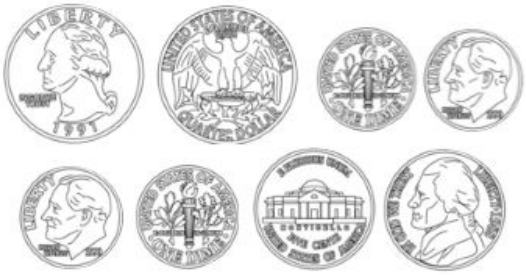

Value_____

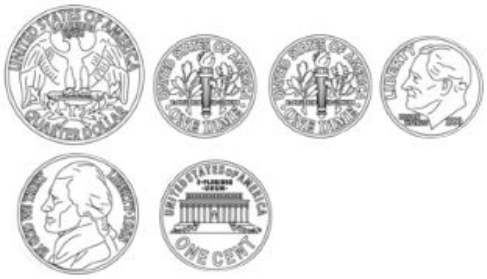

Value_____

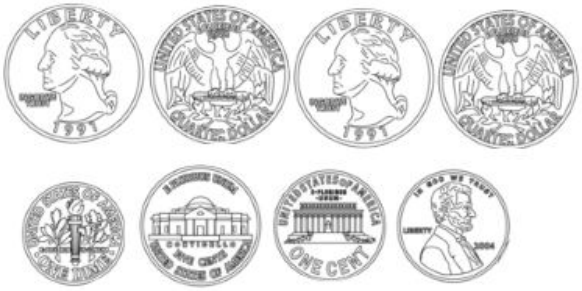

Value_____

RoomRecess.com